INDIAN SCHOOL NIZWA - WORKSHEET

MATHEMATICS

CH-7 MEASUREMENT

Name: _____ **Date:**_____ **Class: I Sec:** ___

1.

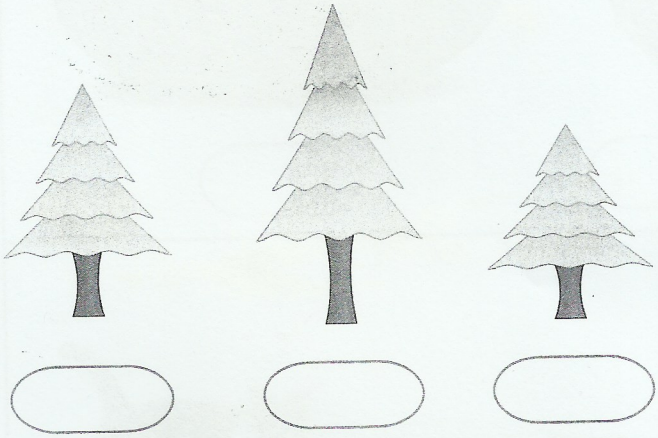

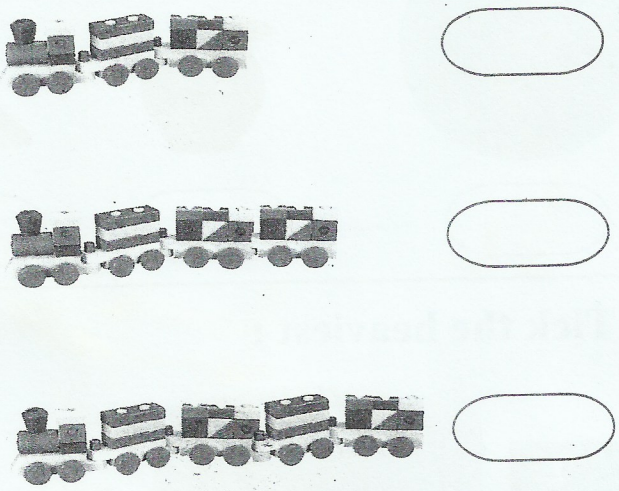

Tick the longest object :

2.

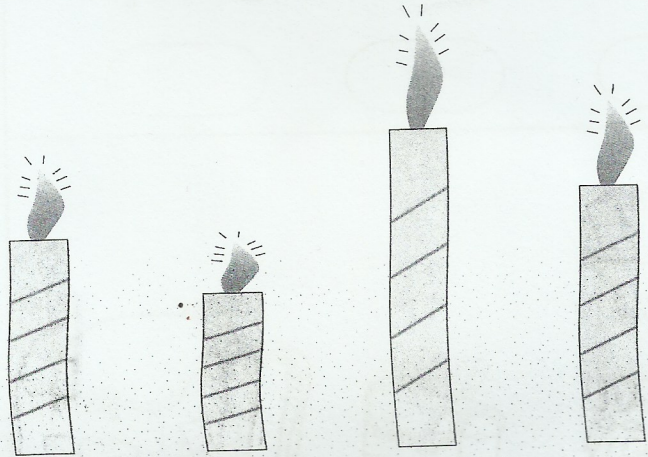

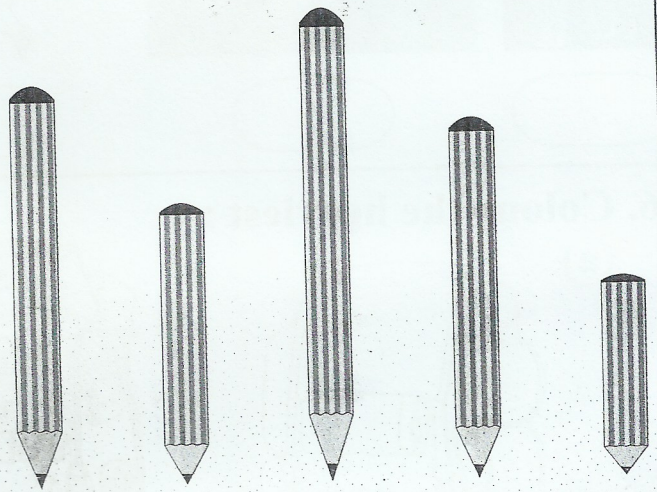

Tick the shortest object :

3.

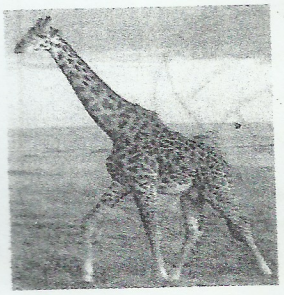

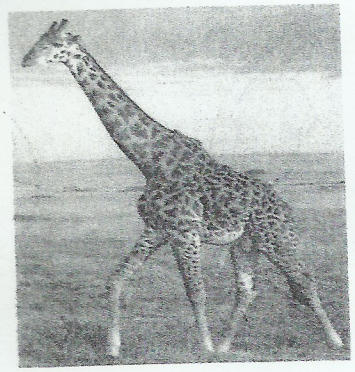

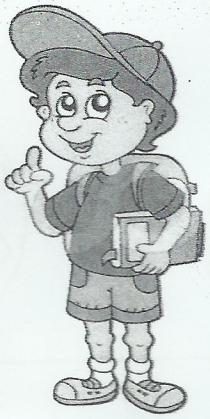

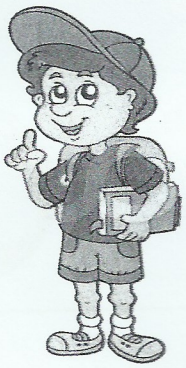

Tick the taller :

4.

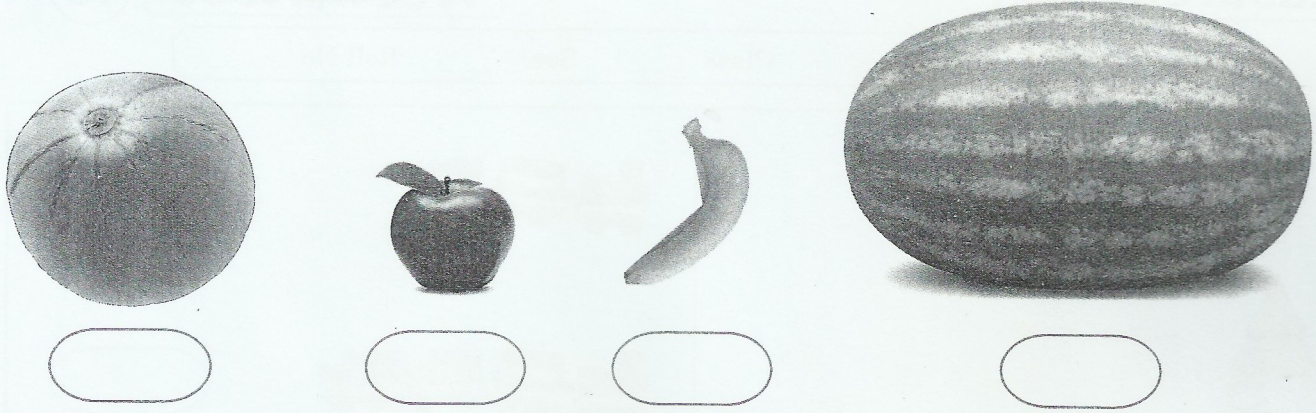

Tick the heaviest :

5.

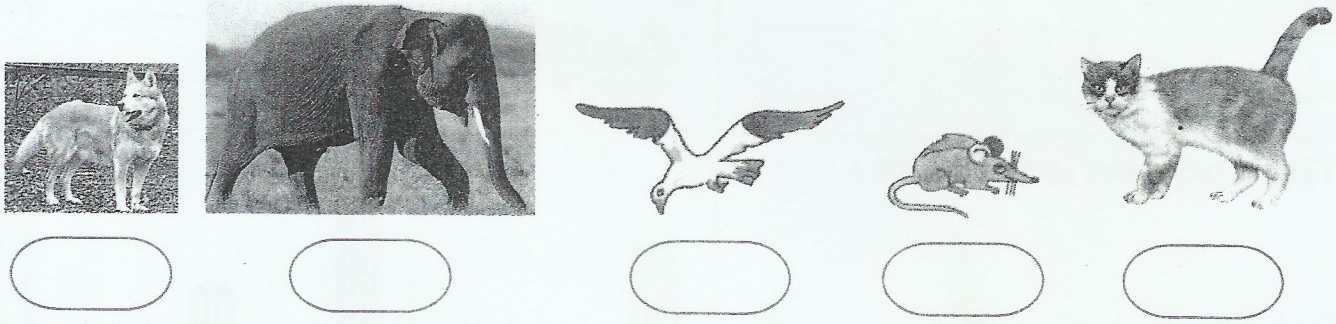

Tick the heaviest :

6. Colour the heaviest :

(a)

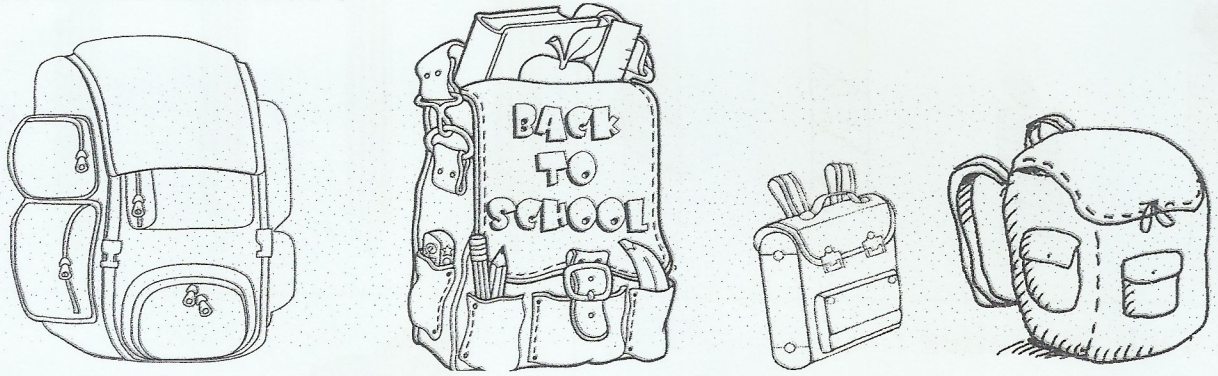

(b)

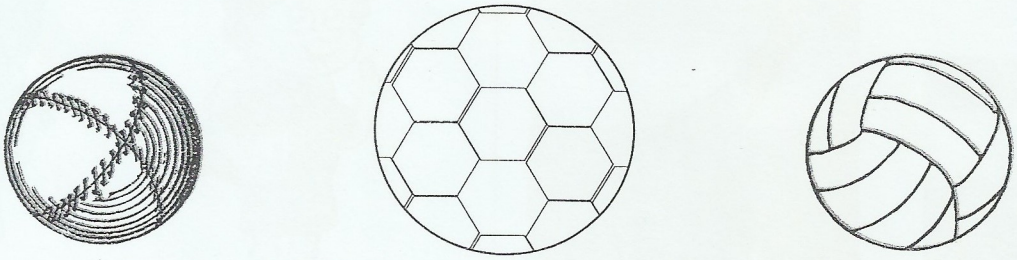